Worksheet 10: Calculating Impulse from a Force-Time Graph

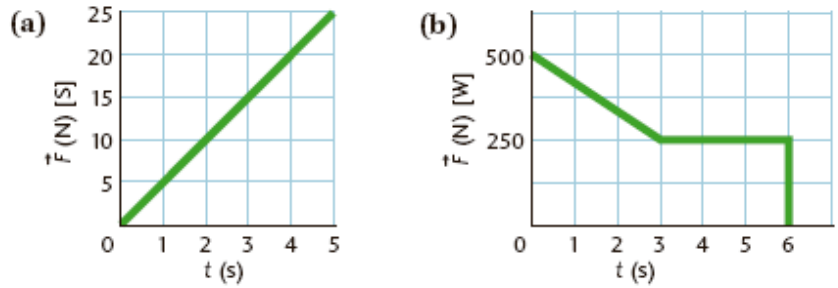

1 Calculate the impulse for each situation

2 Find the impulse on the object from the following graphs:

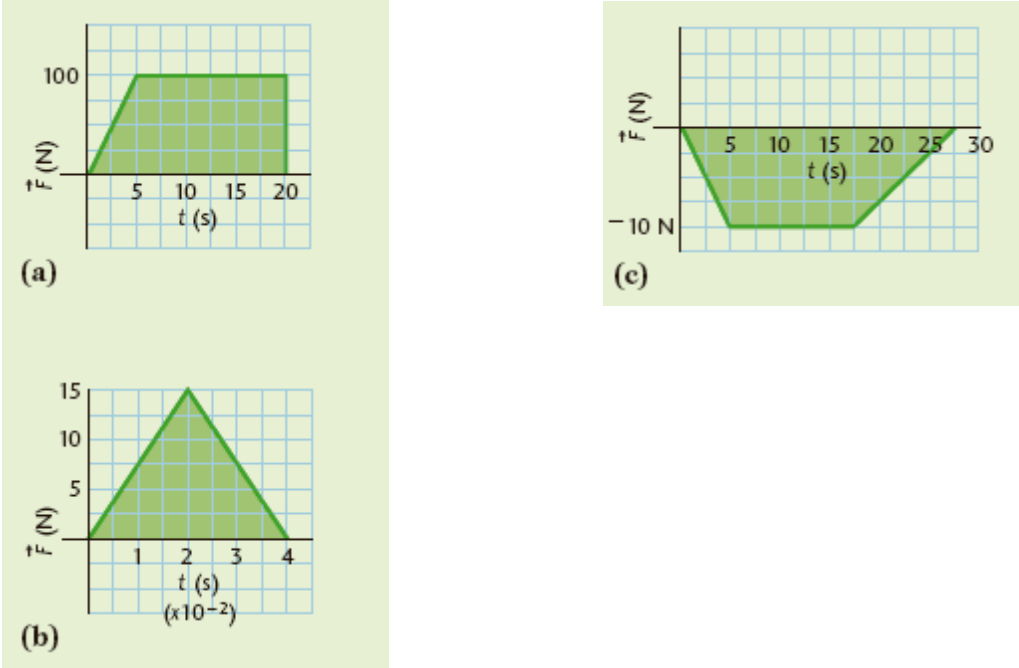

3 Calculate the impulse for the first 0.9 s.

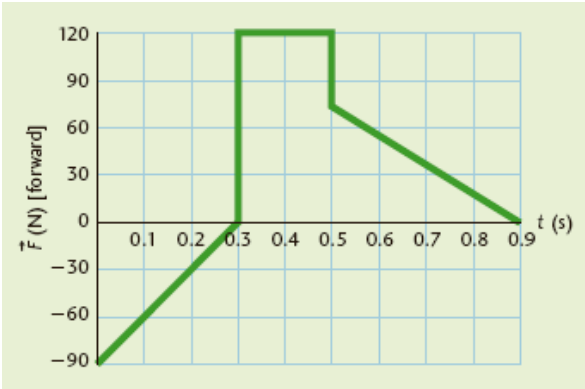